Creating Clocks Name:

Draw the hour and minute hand on the clock so it represents the time shown.

1) 6:30

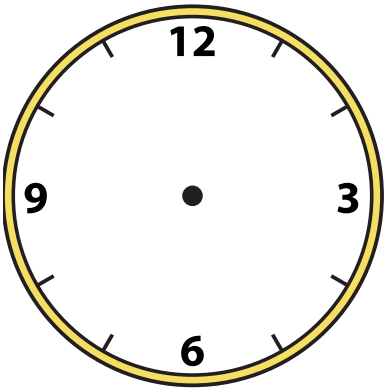

2) 5:45

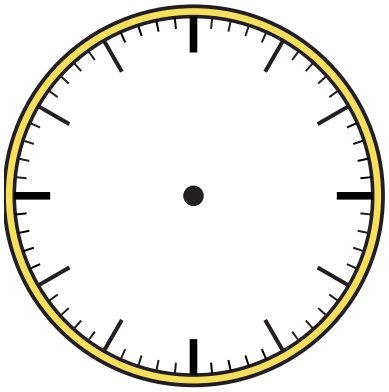

3) 4:15

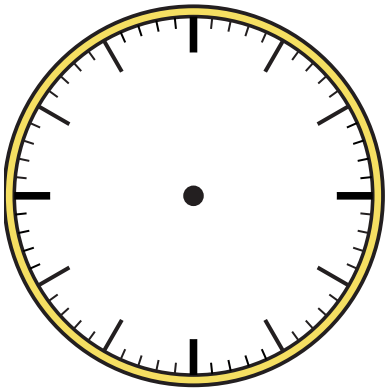

4) 9:15

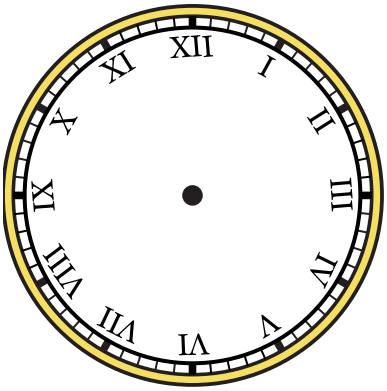

5) 4:00

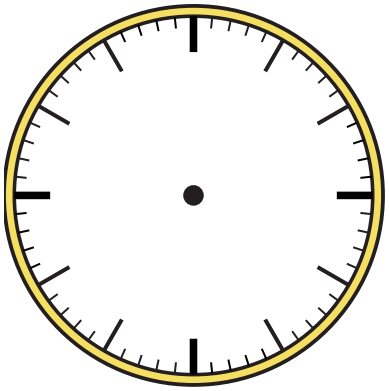

6)

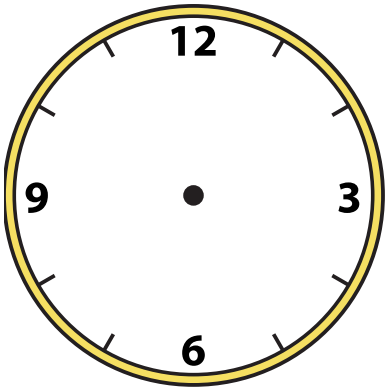

11:30

7) 4:45

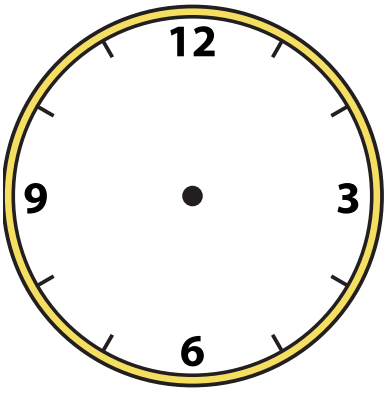

8)

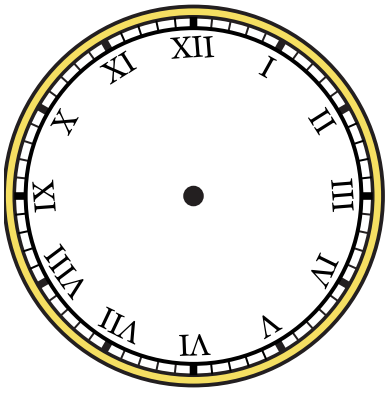

12:15

9)

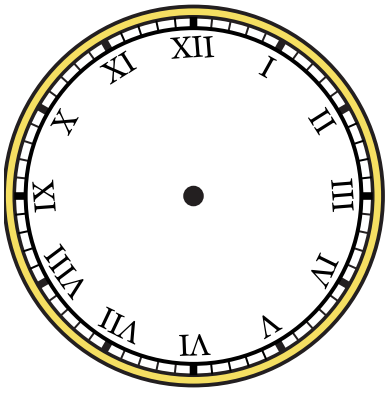

12:45

Creating Clocks Name: **Answer Key**

Draw the hour and minute hand on the clock so it represents the time shown.

1) 6:30

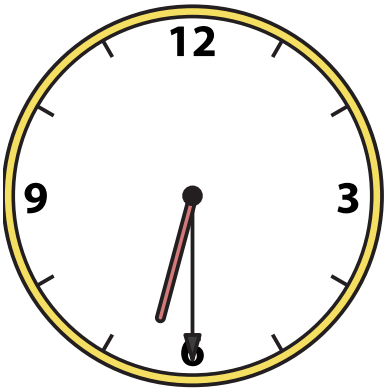

2) 5:45

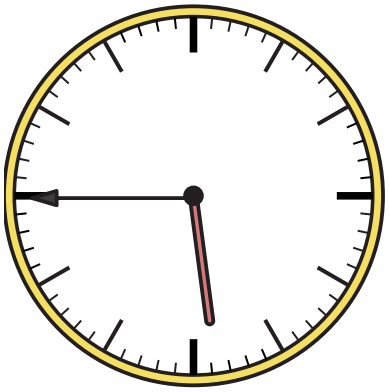

3) 4:15

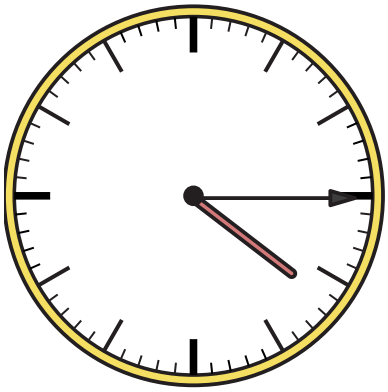

4) 9:15

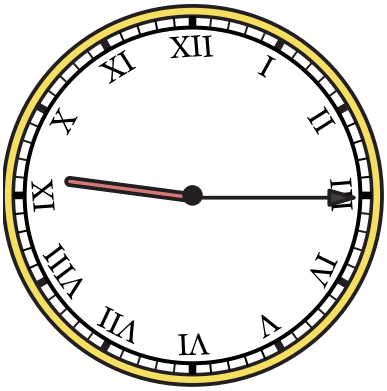

5) 4:00

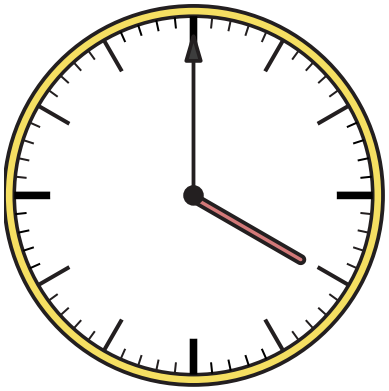

6)

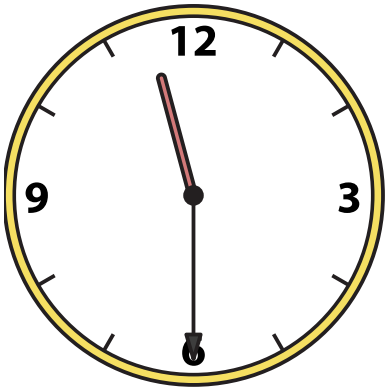

11:30

7) 4:45

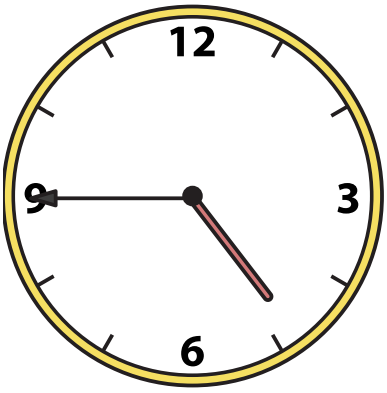

8)

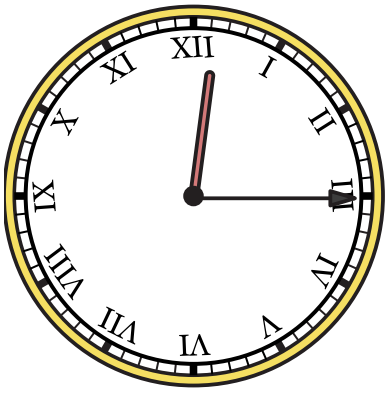

12:15

9)

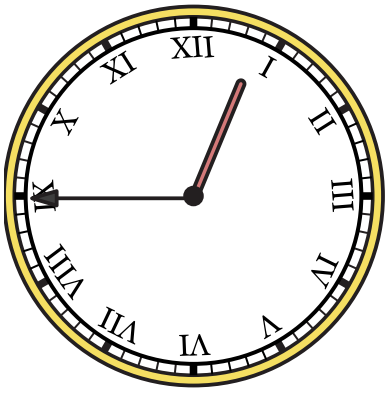

12:45